



Kopieringsunderlag 46b: Algebraiska uttryck 2

1. Skriv på vågen vad lasten väger, om $x = 40$ kg.

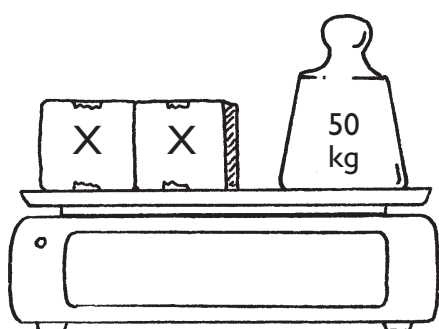
a.



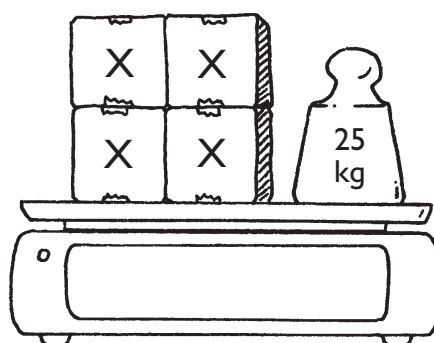
b.




c.




d.




e.



f.



g.



h.

